Physics ATAR - Year 11

Nuclear Physics Unit Test 2018

Mark: /58

= %

Teachers Initials:_____

Name:

Time Allowed: 50 minutes

Notes to Students:

- You must include **all** working to be awarded full marks for a question.
- Marks will be deducted for incorrect or absent units and answers stated to an incorrect number of significant figures.
- **No** graphics calculators are permitted – scientific calculators only.

Question 1 **(4 marks)**

The following isotopes are used extensively for various medical purposes.

(a) State the chemical symbol for element 43.

(b) State the number of neutrons in Co-58.

(c) State the mass number of the element that results from beta negative decay of I-131.

(d) State the nuclide formed from neutron capture by boron-10.

Question 2 **(7 marks)**

An Hg-196 nucleus is bombarded by a neutron producing Au-195 and an unknown product particle.

(a) Determine **and name** the unknown product particle by writing the nuclear equation. (3 marks)

(b) Determine the half-life of gold-195 if it takes 9.30×10^{2} days for 1.60×10^{-4} g of gold-195 to decay to 2.50×10^{-6} g. (4 marks)

Question 3

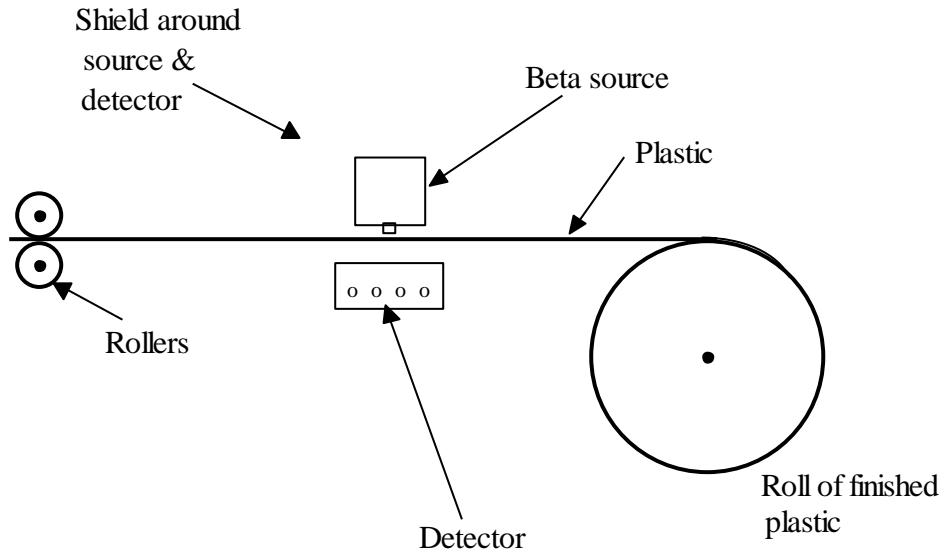

(10 marks)

In a factory that manufactures plastic the thickness of the plastic is monitored by a thickness recorder. The plastic passes between a **beta negative** particle source and a detector as shown in the diagram below. When the roller maintains an ideal pressure on the plastic, a reading of between 85-95 Bq is detected. The table below shows the readings on the detector (in counts per second) during one production run.

time interval (minutes)	0 - 2	2 - 4	4 - 6	6 - 8	8 -10	10 - 12	12 - 14	14 - 16	16 - 18	18 - 20
Counts/s	89	90	88	89	91	170	172	172	168	169

(a) Explain the possible cause for the reading that occurs between the 10-12 minute interval compared to the 8-10 minute interval.

(2 marks)

_____

_____

_____

_____

_____

_____

(b) The beta source and detector are covered by shields. Explain what the shielding should be made of to provide the **MINIMUM** necessary protection for workers who are near the beta source.

(3 marks)

_____

_____

_____

_____

_____

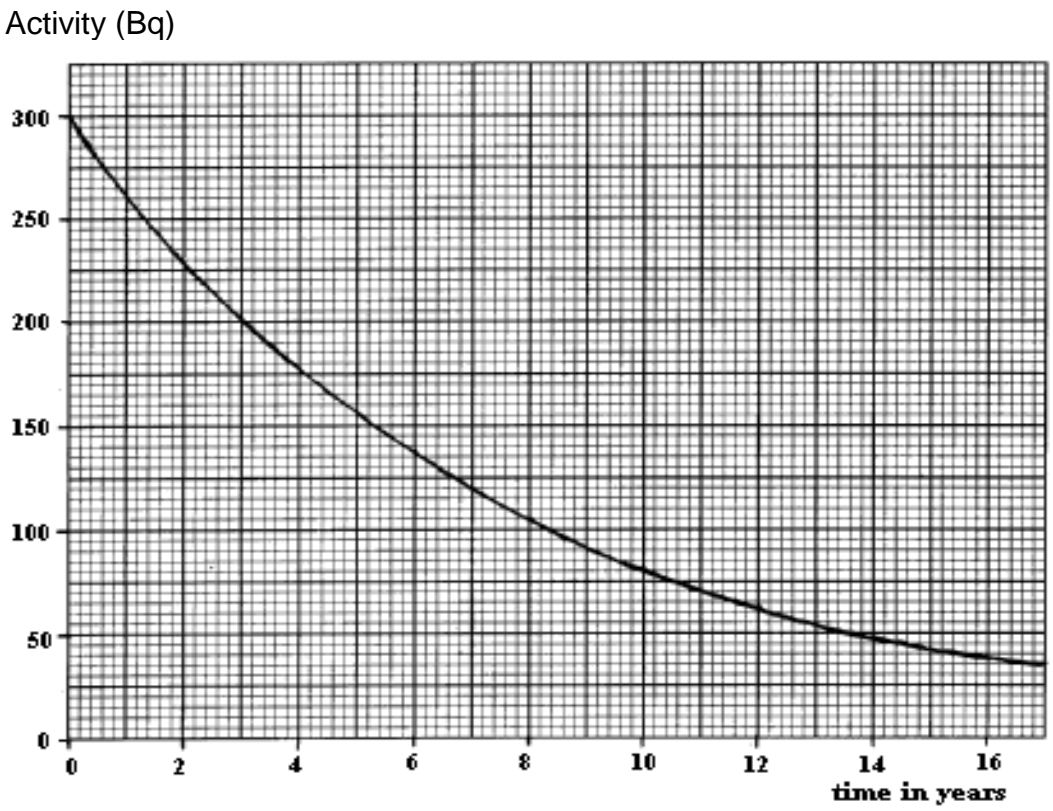

The radioactive decay curve for the beta particle source that was used in the thickness detector is shown below.

(c) Use the graph to determine the half-life of the beta source. Include lines on the graph to clearly how you determined the average half-life.

(3 marks)

(d) Explain whether an alpha emitter would be a more suitable radiation source to be used in the thickness detector.

(2 marks)

_____

_____

_____

_____

_____

Question 4 **(15 marks)**

The Crab nebula is a remnant of a supernova seen in AD 1054. A supernova is the violent explosion of a star. A possible energy releasing process in a supernova is represented by the following equation.

$${}^{13}_{6}C + {}^{4}_{2}He \rightarrow {}^{b}_{a}X + {}^{0}_{1}Y + 3.5488 \times 10^{-13}\text{J}$$

(a) Name this type of nuclear reaction.

(1 mark)

(b) Name the element represented by 'X'.

(2 marks)

(c) Name particle represented by 'Y'.

(1 mark)

(d) Determine the mass equivalent in kilogram of the energy released in this nuclear reaction.

(3 marks)

(e) Use the data listed in the table (on right) and the value determined in part (**d)** to calculate the mass of element X (assume it is at rest).
(If you do not have an answer to part d use 3.10×10^{-27} kg)

(3 marks)

Name	**Mass of atom (kg)**
Carbon-13	21.5912×10^{-27}
Helium-4	6.6460×10^{-27}
Y	1.6748×10^{-27}

(f) The Carbon-13 atom has an atomic mass of 13.003355 u. Calculate the binding energy per nucleon of the carbon -13 atom in eV.

(5 marks)

Name	**Mass of atom (u)**
Proton	1.007 276
Neutron	1.008 665
Electron	0.000 548 58
Hydrogen	1.007 825

Question 5 **(12 marks)**

A 90.0 kg person accidentally inhales a mass of tritium that has an activity of 1.30×10^{10} Bq and a half-life of 12.3 years.

Assume that the tritium spreads uniformly throughout the body and that each decay leads on average to the absorption of 5.00 keV of energy from the electrons emitted in the decay.

(a) Write a nuclear reaction for the decay of the tritium.

(2 marks)

(b) Determine the energy emitted in joules from the decay of tritium for a period of one second.

(3 marks)

(c) Assuming a constant rate of decay, determine the absorbed dose for the person over a period of one week.

(4 marks)

(d) Would it be reasonable to use tritium as a radioisotope in medical treatment or diagnosis? Explain your reasoning.

(3 marks)

_____

_____

_____

_____

_____

_____

Question 6 **(10 marks)**

When a uranium-235 nucleus absorbs a neutron, many fission products are possible. One such reaction in a nuclear power plant results in the formation of lanthanum-148 (La), bromine-85 (Br) and neutrons.

(a) Write an equation for this reaction and identify the number of neutrons produced.

(2 marks)

(b) Describe how the neutrons released in this reaction differ from those that took part in the initial fission reaction.

(2 marks)?

_____

_____

Many of the products of fission reactions are radioactive but are not able to be used in the reactor. This waste is taken from the site and stored permanently in a safe and secure place where its activity can be monitored. The measured activity from some radioactive waste when it was first removed from the reactor was 128 Bq above the background count of 2.00 Bq.

(c) Explain what is meant by the term ‘background count’ and give an example of a source that contributes to it.

(2 marks)

_____

_____

(d) If the average half-life of the waste in part (c) is taken as being 7.50×10^4 years, calculate how long it will take for its activity to reach the same level as the background count.

(4 marks)

END OF TEST